Name :

Class :

Let's Count the Fruits & Veggies

Count and write down the number of fruits

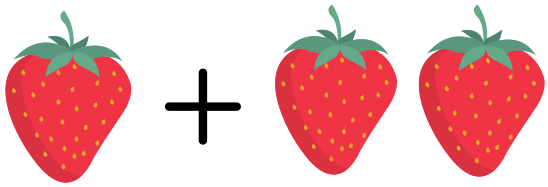

1 + 2 = ...

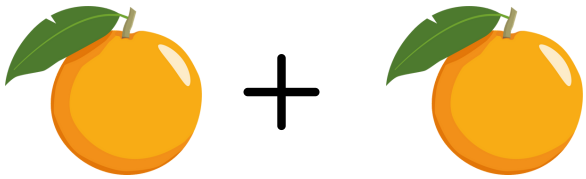

1 + 1 = ...

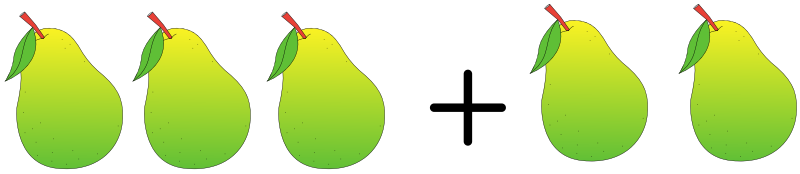

3 + 2 = ...

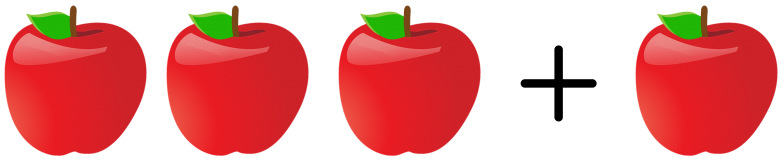

4 + 1 = ...

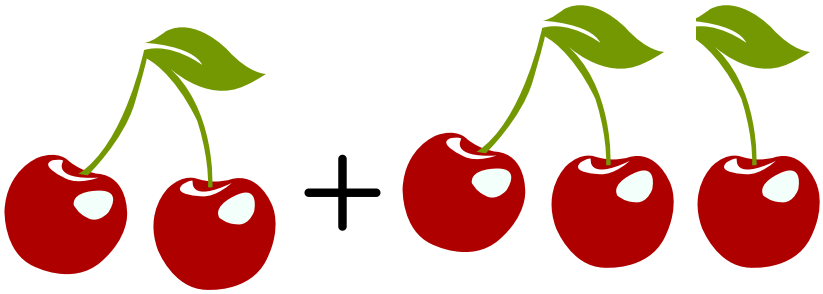

2 + 3 = ...

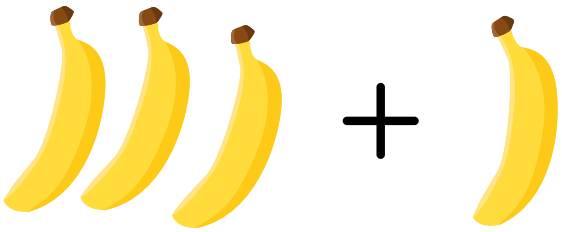

3 + 1 = ...

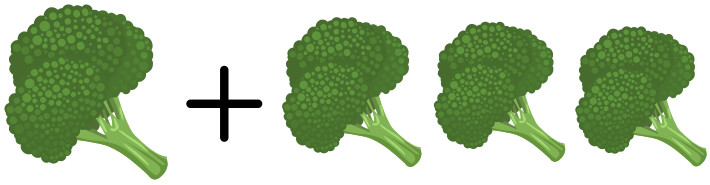

1 + 3 = ...

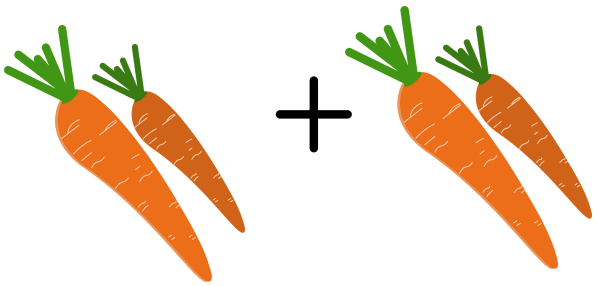

2 + 2 = ...

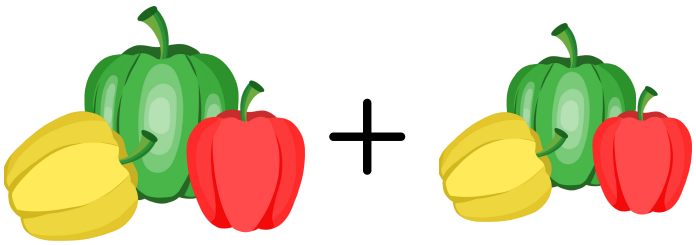

3 + 3 = ...

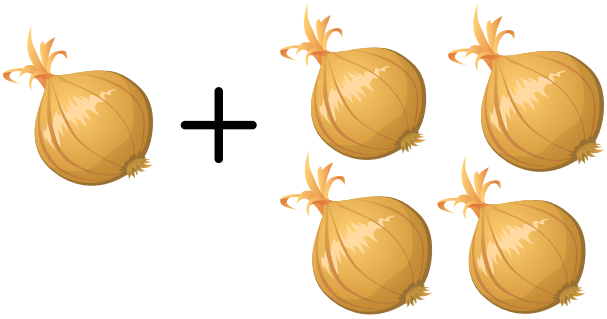

1 +4 = ...

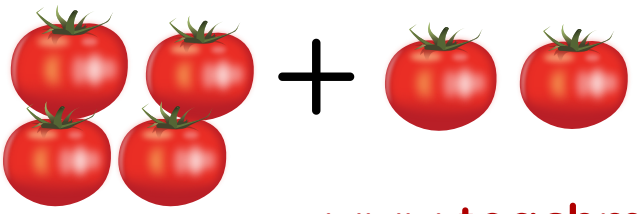

4 + 2 = ...