Name: _____ Date: _____

Finger Addition

Count the fingers, fill in the boxes and complete the additions.

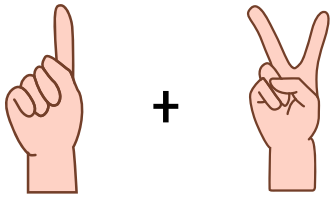

+ + =

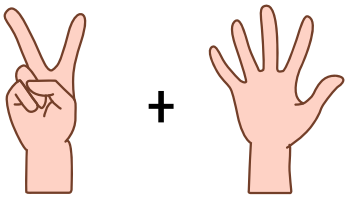

+ + =

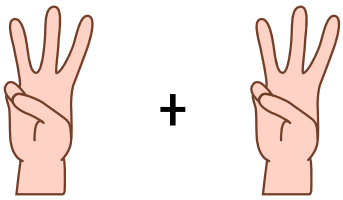

+ + =

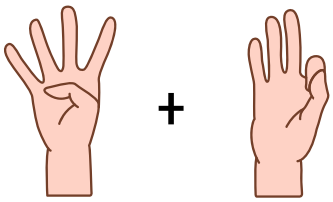

+ + =

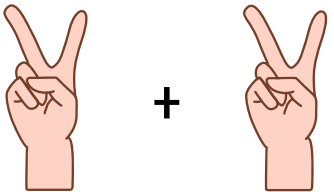

+ + =

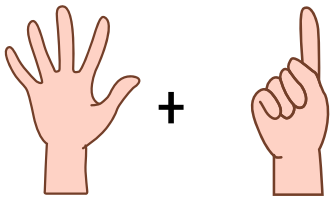

+ + =

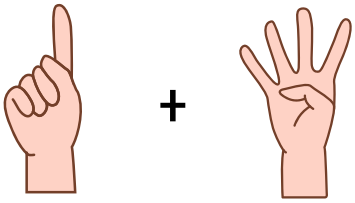

+ + =

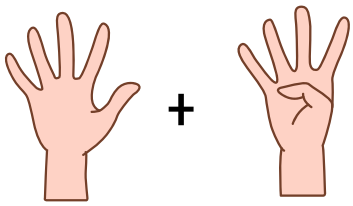

+ + =

Name:_____ Date: _____

Finger Addition

Count the fingers, fill in the boxes and complete the additions.

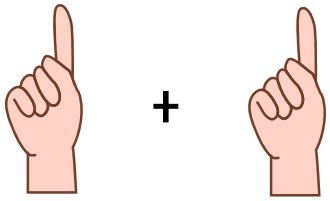

+ = +

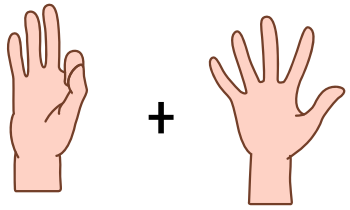

+ = +

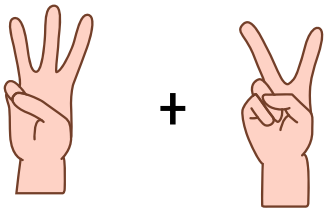

+ = +

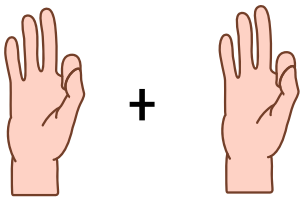

+ = +

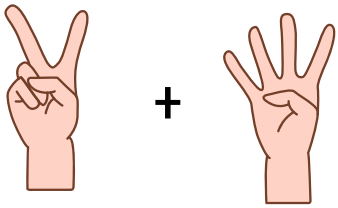

+ = +

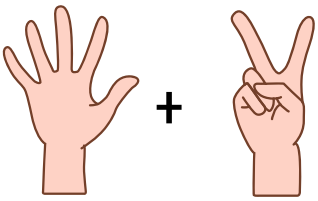

+ = +

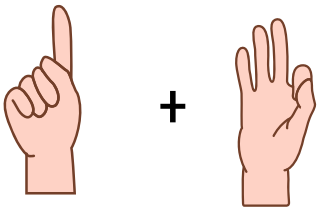

+ = +

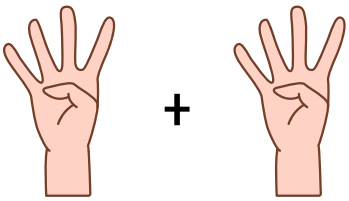

+ = +