


Name \_\_\_\_\_


Date \_\_\_\_\_

# COUNTING 16-20


How many items do you see in each box? Color the correct number.




20      18      19



16      18      20



17      18      19




19      18      17

Name \_\_\_\_\_


Date \_\_\_\_\_

# COUNTING 16-20

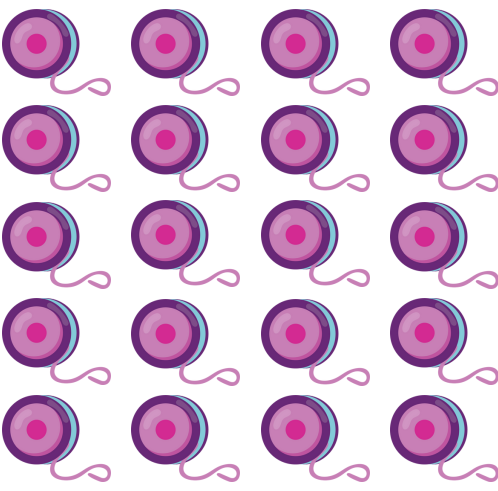
How many items do you see in each box? Color the correct number.




19      18      20



19      17      16



18      20      19




17      16      18

Name \_\_\_\_\_


Date \_\_\_\_\_

# COUNTING 16-20


How many items do you see in each box? Color the correct number.




19      18      20



18      20      16



16      17      19




19      18      17

Name \_\_\_\_\_

Date \_\_\_\_\_


# COUNTING 16-20

How many items do you see in each box? Color the correct number.




A box containing 18 brown round items, possibly cookies, arranged in three rows of six and two items at the bottom.

20      18      16




A box containing 17 pink round items, possibly pomegranates, arranged in three rows of five and three items at the bottom.

18      19      17



A box containing 16 orange round items, possibly peaches, arranged in four rows of four.

18      16      17



A box containing 17 watermelon items, arranged in four rows of five and two items at the bottom.


17      20      19

Name \_\_\_\_\_


Date \_\_\_\_\_

# COUNTING 16-20


How many items do you see in each box? Color the correct number.




20      18      16



18      20      19



16      18      17



17      20      18