Name: _____ Date: _____

How many?

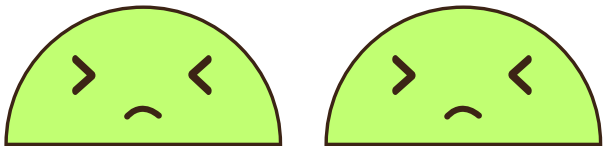

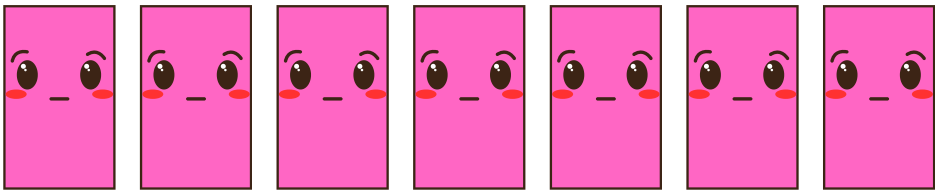

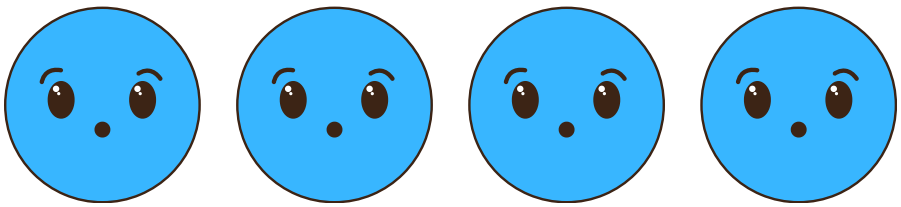

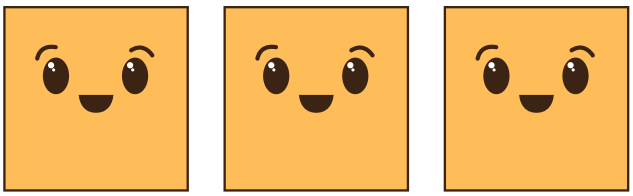

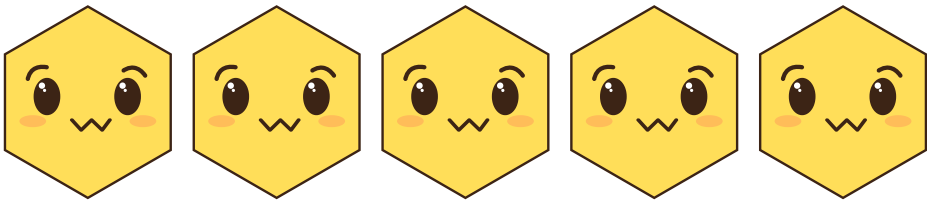

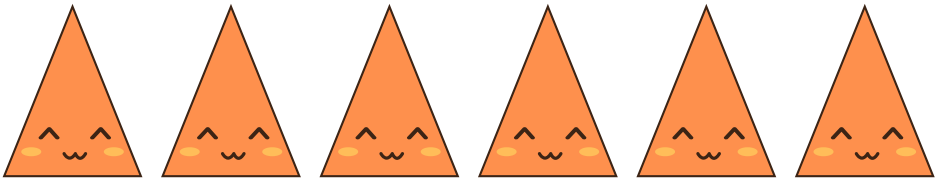

Count the 2D shapes and write the numbers (1–10) in the boxes.

Name: _____ Date: _____

How many?

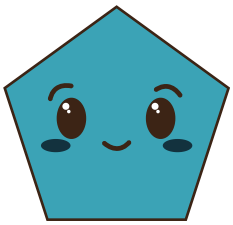

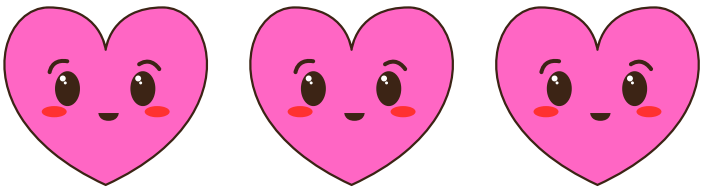

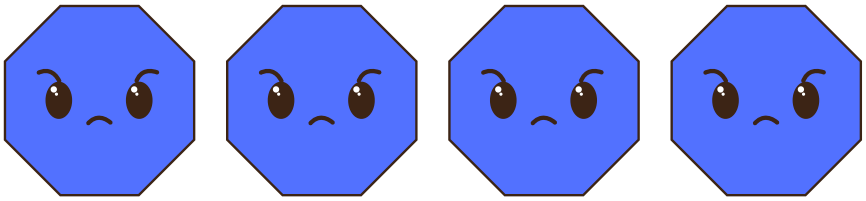

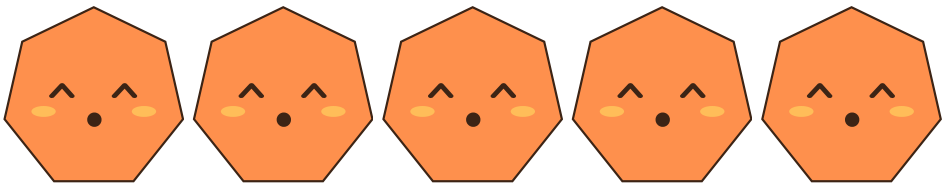

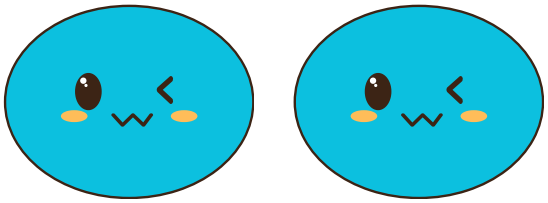

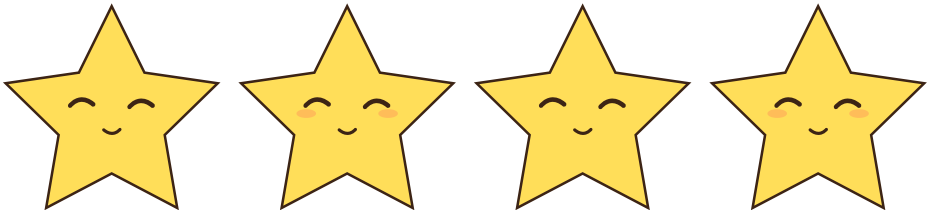

Count the 2D shapes and write the numbers (1–10) in the boxes.

Name: _____ Date: _____

How many?

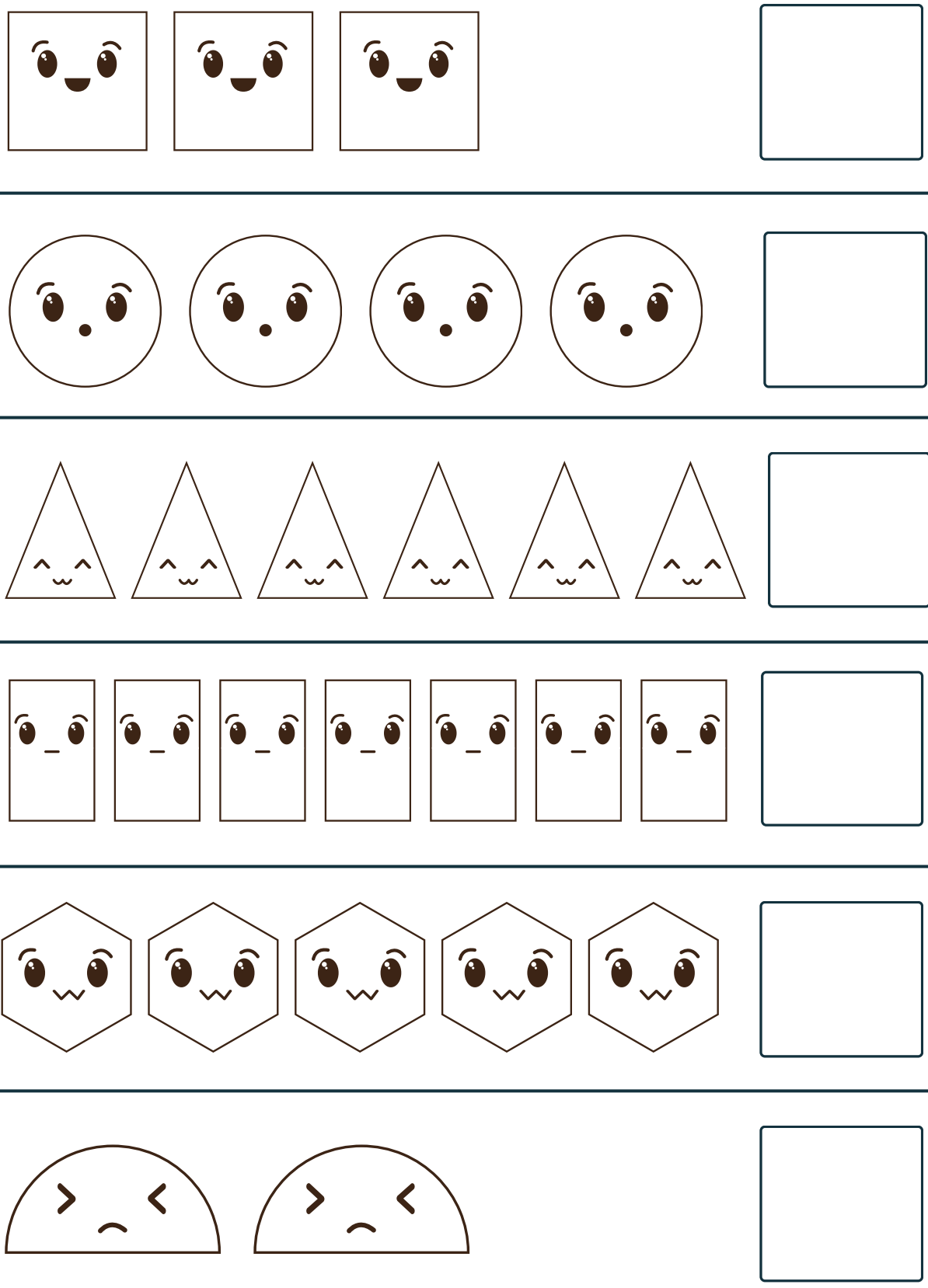

Count the 2D shapes and write the numbers (1–10) in the boxes.

Name: _____ Date: _____

How many?

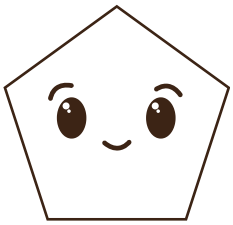

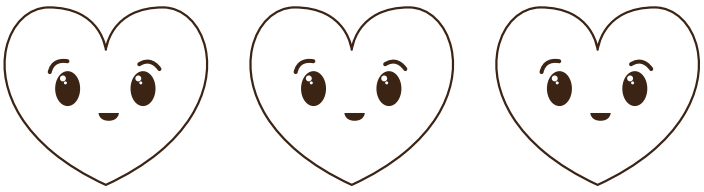

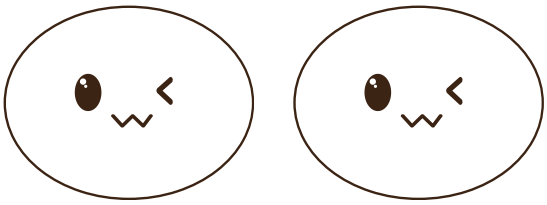

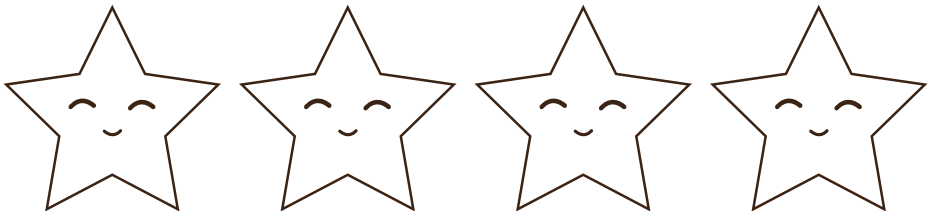

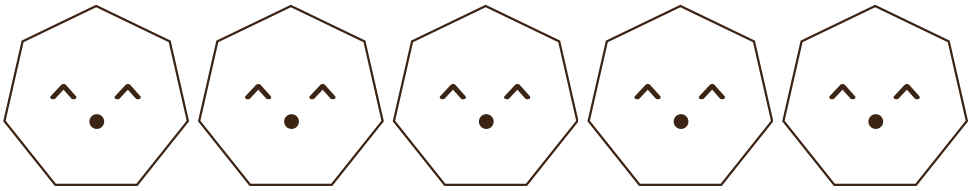

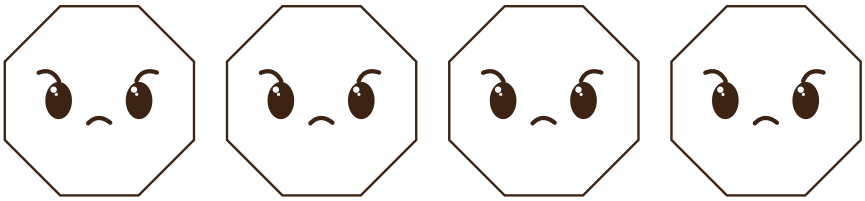

Count the 2D shapes and write the numbers (1–10) in the boxes.