Name _____ Date _____

COUNTING 11-15

Count the number of each item and write the number in the box.

1. 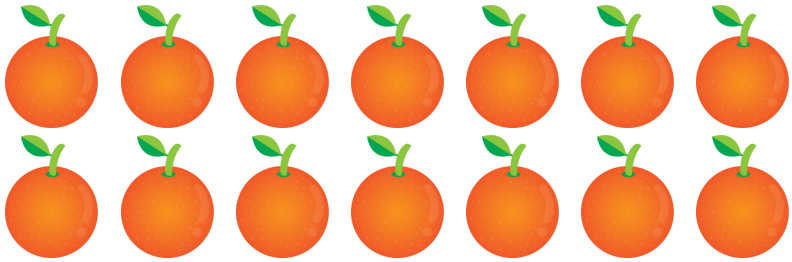

2. 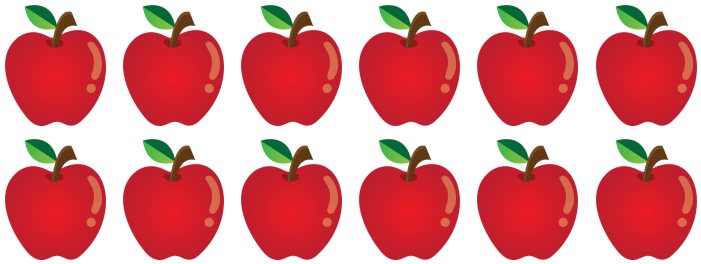

3. 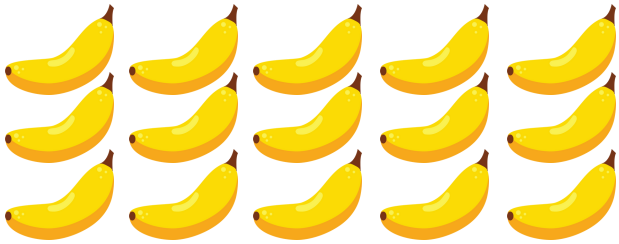

4. 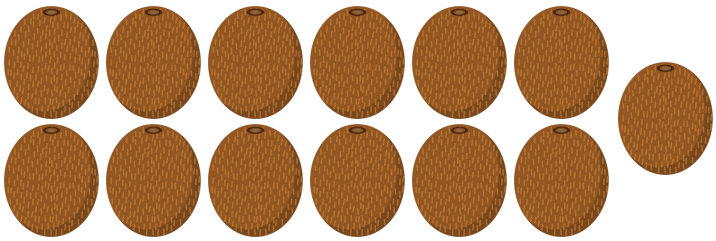

5. 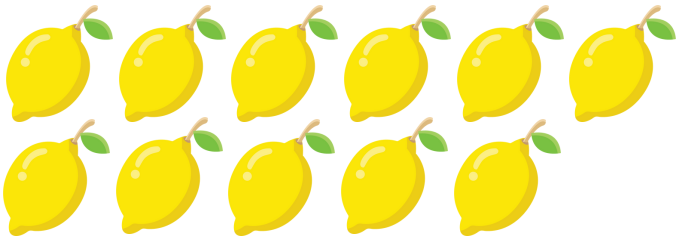

Name _____ Date _____

COUNTING 11-15

Count the number of each item and write the number in the box.

1.

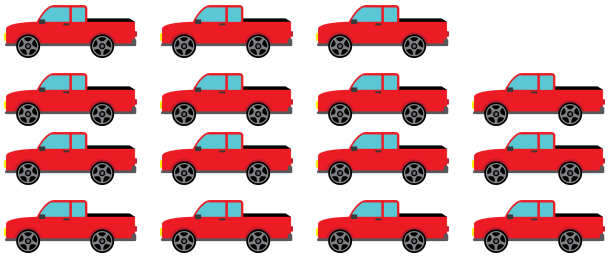

2.

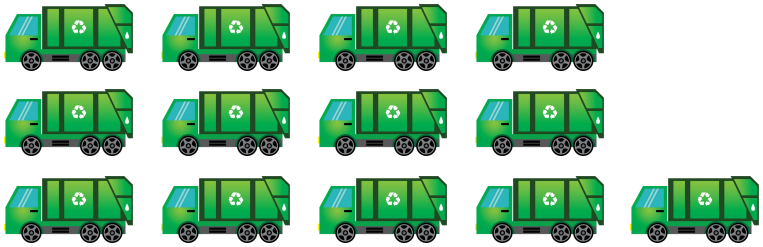

3.

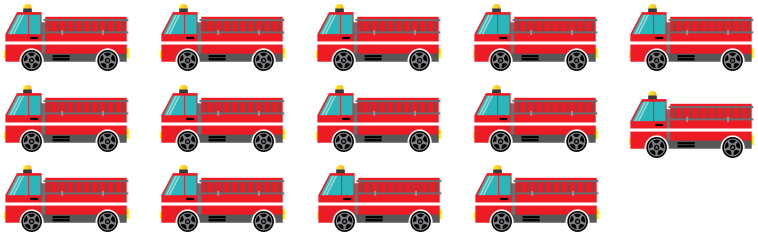

4.

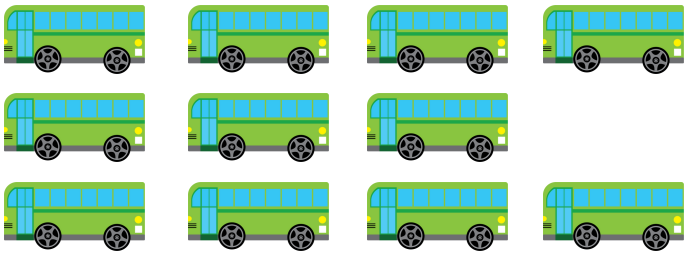

5.

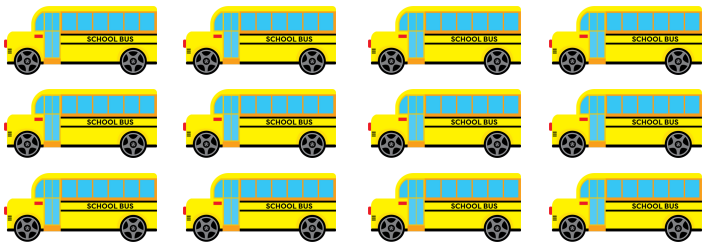

Name _____ Date _____

COUNTING 11-15

Count the number of each item and write the number in the box.

1. 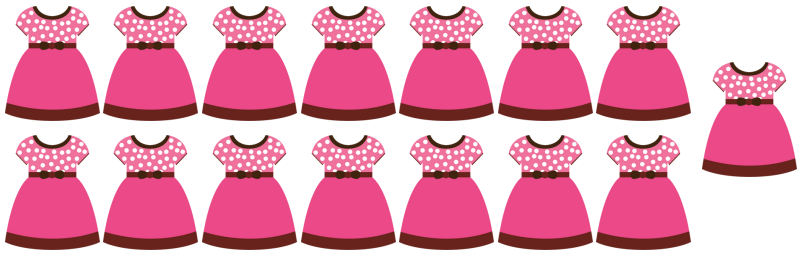

2. 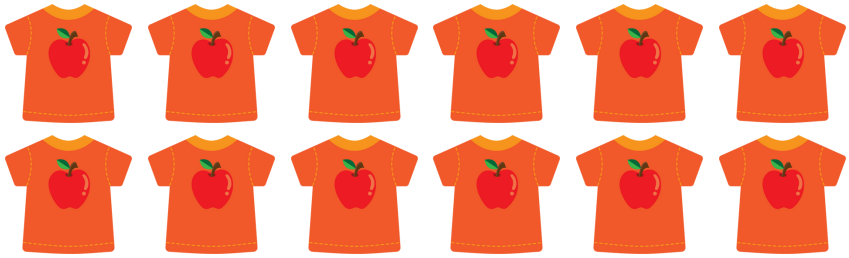

3. 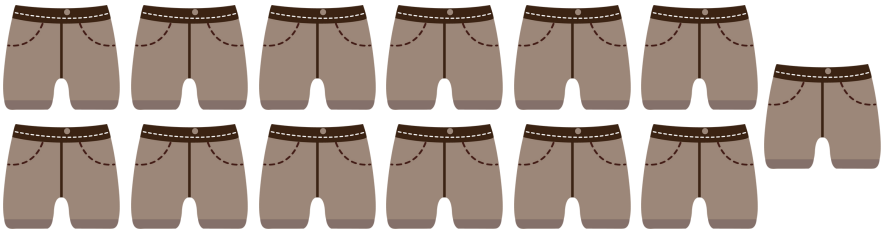

4. 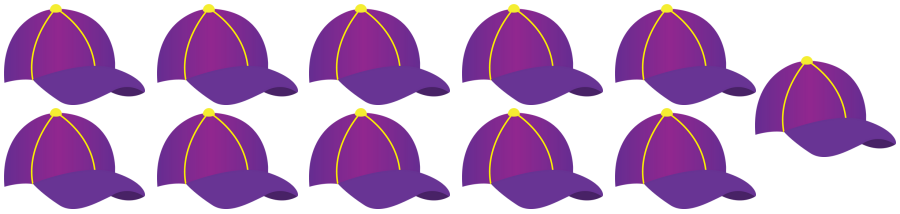

5. 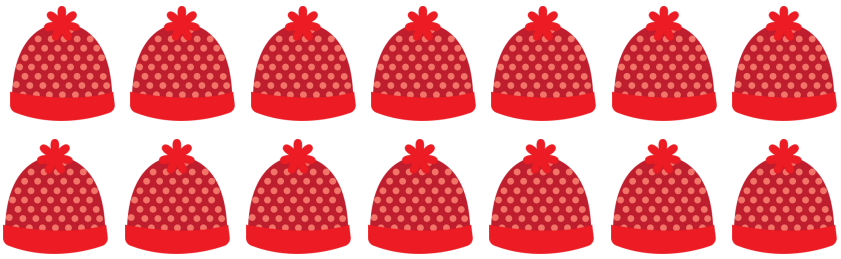

Name _____ Date _____

COUNTING 11-15

Count the number of each item and write the number in the box.

1. 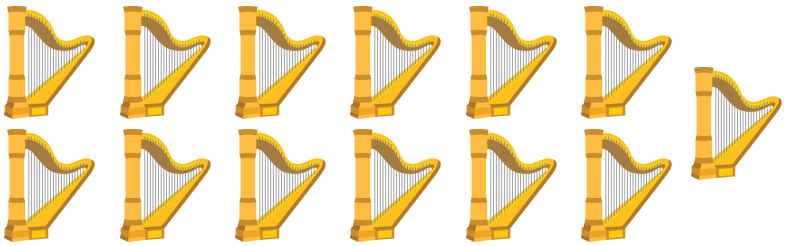

2. 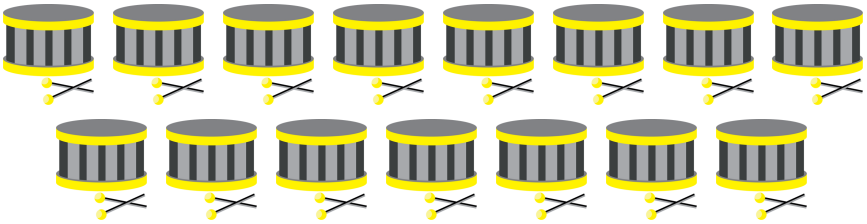

3. 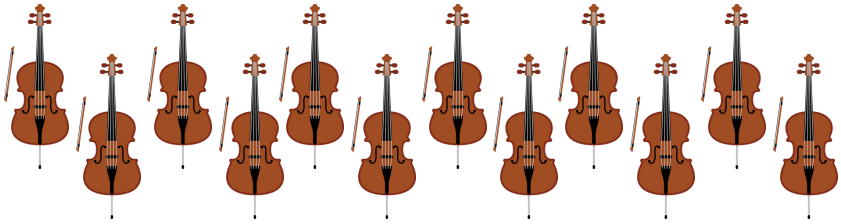

4. 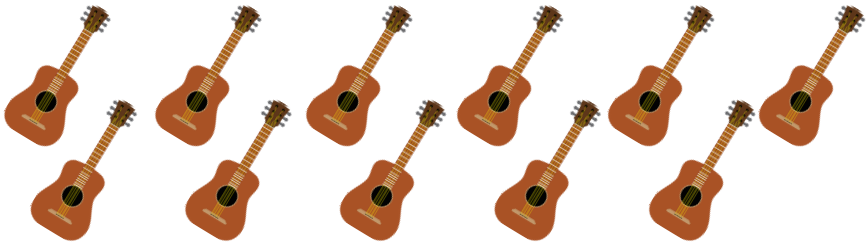

5. 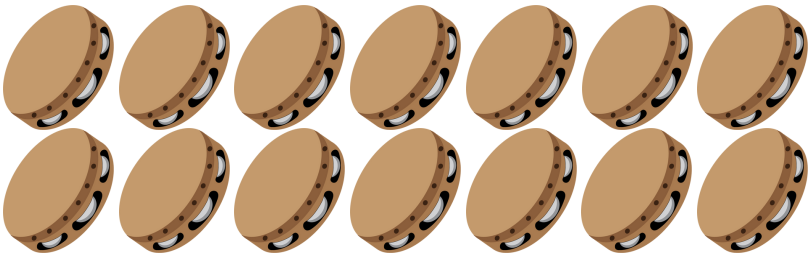

Name _____ Date _____

COUNTING 11-15

Count the number of each item and write the number in the box.

1.

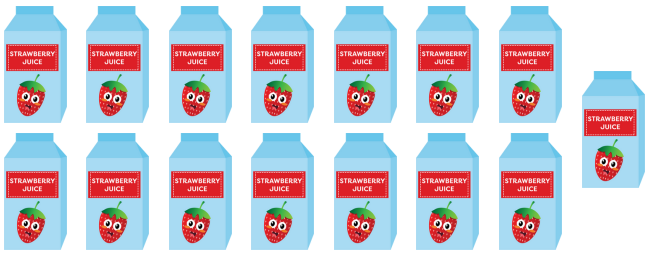

2.

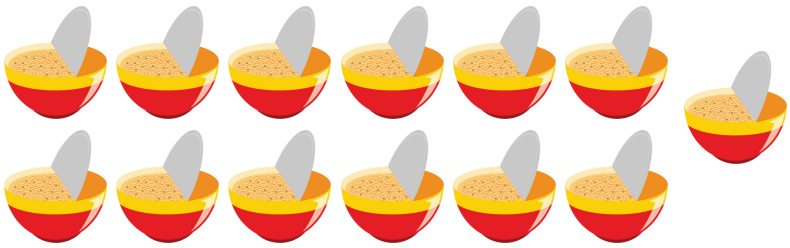

3.

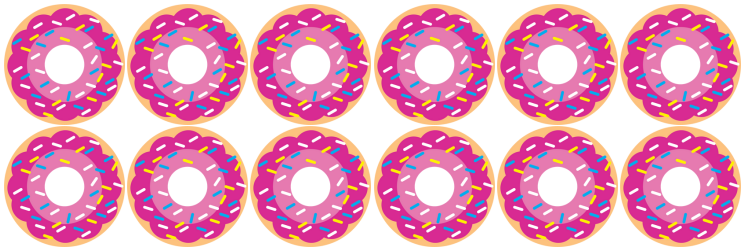

4.

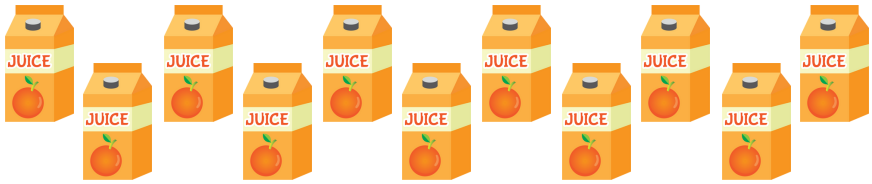

5.

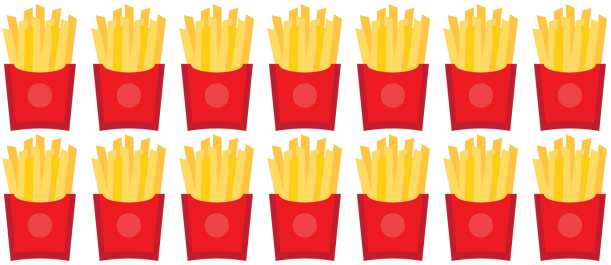