Name: _____ Date: _____

LET'S COUNT SHAPES!

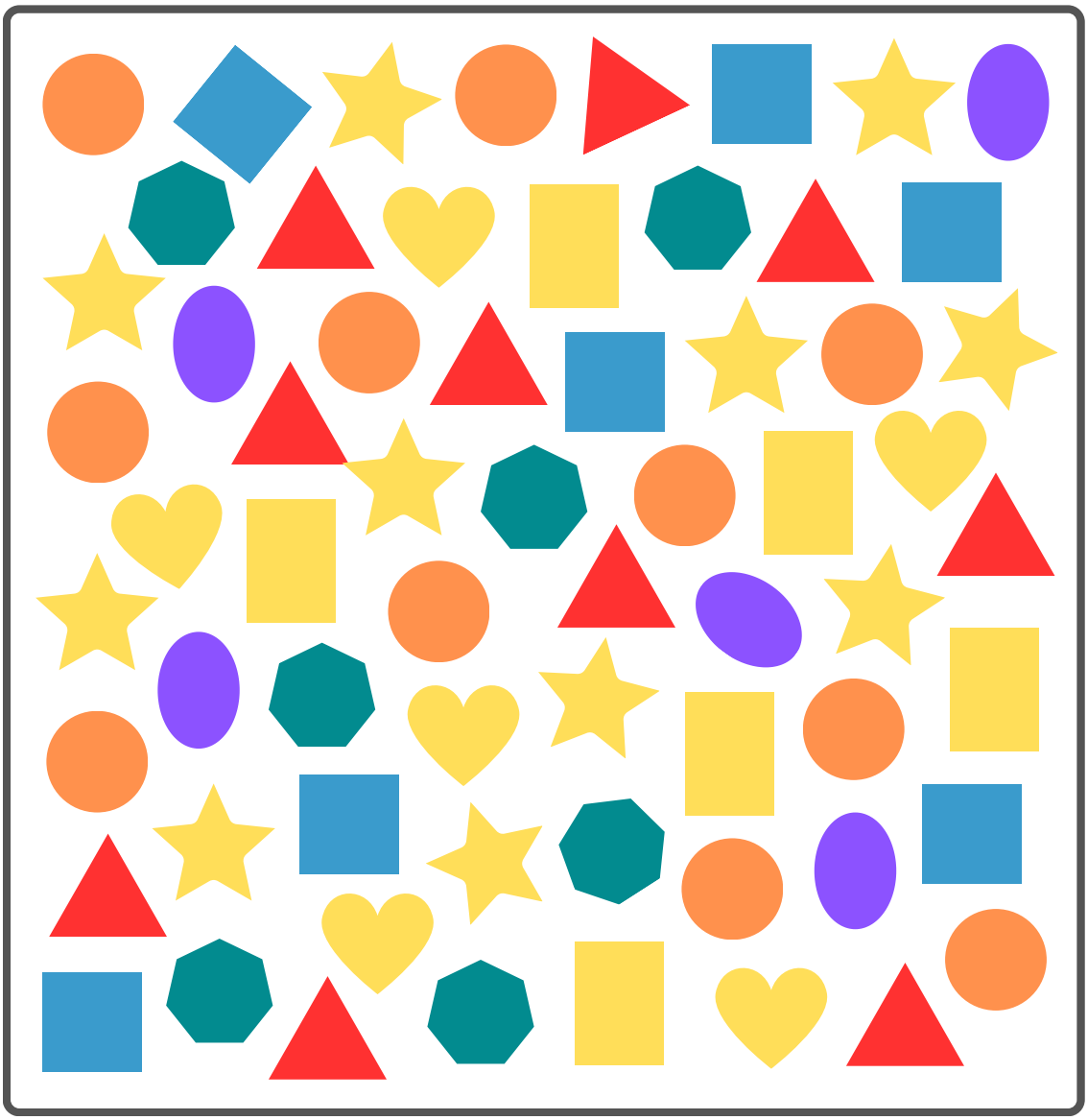

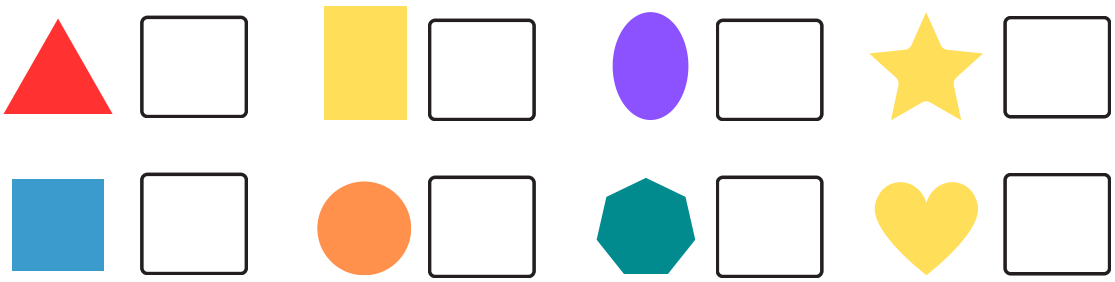

Count and write your answers in the chart below

Teachmett.com